Wednesday Math Page

Base Ten Pieces (Source: mathlearningcenter.org)

1. Label each set of base ten pieces with the correct number word name.

ex

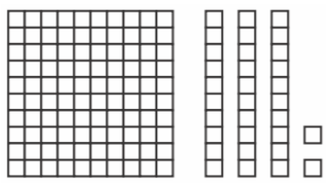

one hundred thirty-two

a

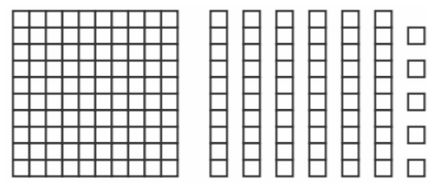

b

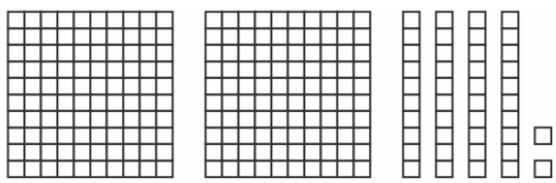

c

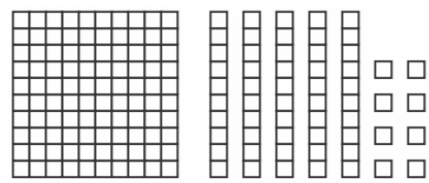

a. _____

b. _____

c. _____

Which One Doesn't Belong? (http://wodb.ca/)

2.

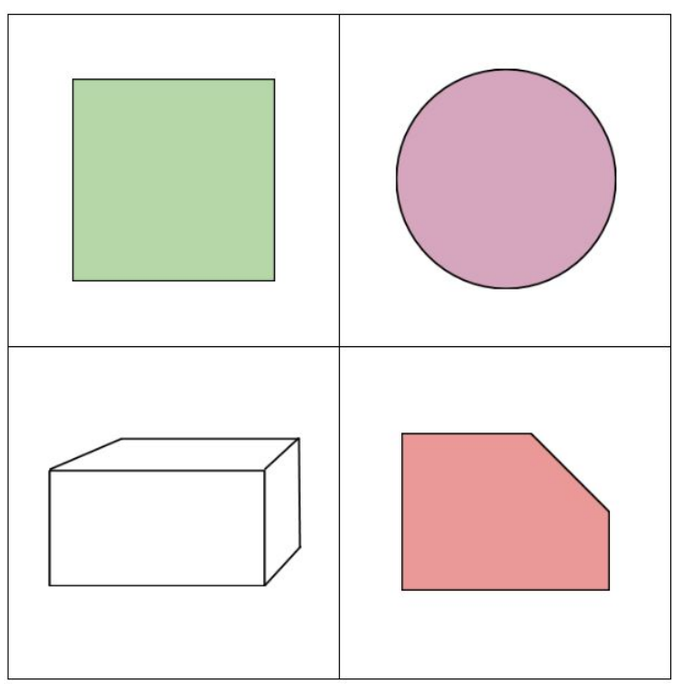

Choose one shape in this picture that you don't think it belongs with the rest. Explain why. Can you pick another shape and give a different reason?

_____

_____

_____

Visual Pattern (Source: visualpatterns.org)

3.

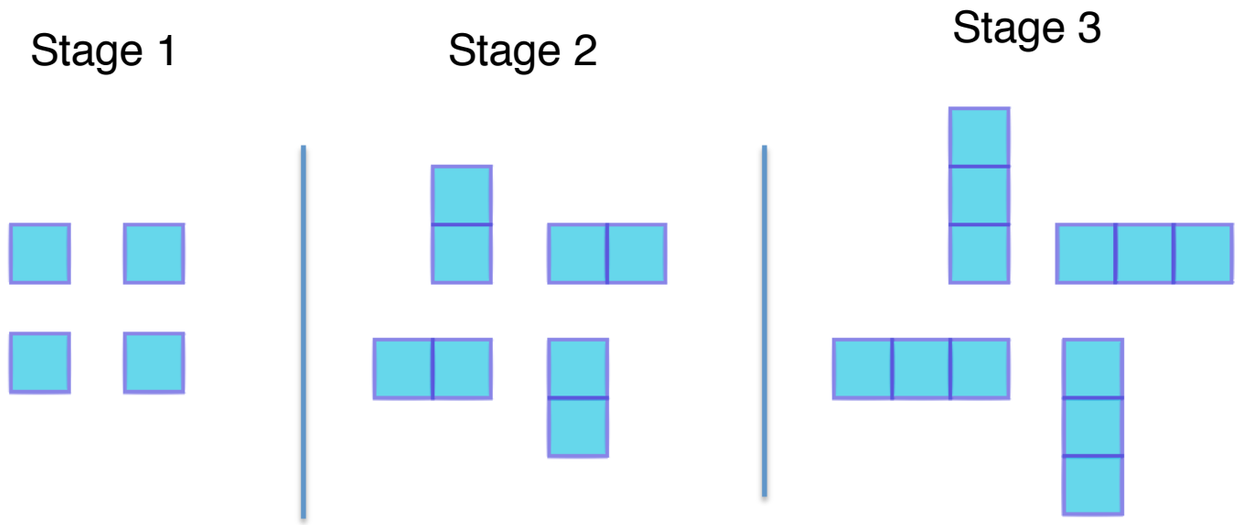

Below is a pattern of squares in stages 1-3 below. Draw what you think stage 4 might look like. Label how many squares are in each stage.

Stage 4:

Number of squares in each stage

Stage 1 _____squares

Stage 2_____squares

Stage 3_____squares

Stage 4 _____squares