Name _____

Fact Families

Directions: Use the numbers at the top to complete each number bond and fact family.

5 7 12	13 7 6
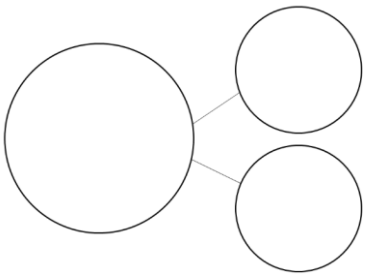	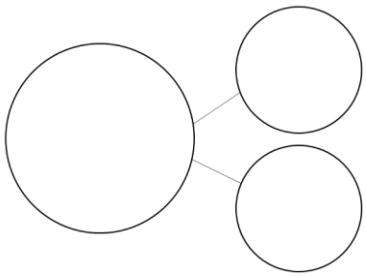
____ = ____ + ____	____ = ____ + ____
____ = ____ + ____	____ = ____ + ____
____ − ____ = ____	____ − ____ = ____
____ − ____ = ____	____ − ____ = ____

11 8 3	8 15 7
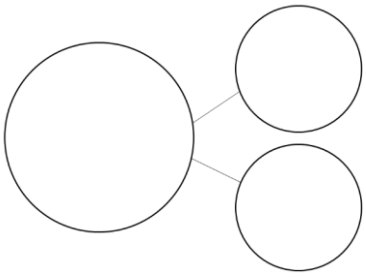	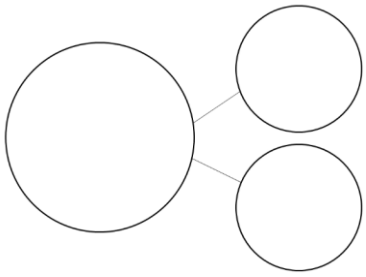
____ + ____ = ____	____ = ____ + ____
____ + ____ = ____	____ = ____ + ____
____ − ____ = ____	____ = ____ − ____
____ − ____ = ____	____ = ____ − ____